RAFA EXAM **INSTRUMENT – AIRPLANE** **Rev 10/2012**

References: AIM, Federal Aviation Regulations, Enroute Low Altitude Charts, Instrument Approach Procedures. (Applicable instrument approach procedures and enroute chart extracts are located at the end of the questions).

1. According to FAR Part 61, a pilot who has not performed and logged six instrument approaches, holds, and course intercepts under actual or simulated instrument conditions in the past six calendar months

   a. may not fly in VFR conditions with a safety pilot.

   b. May not fly IFR as PIC, and must, in the next 6 months regain currency or successfully complete an IPC.

   c. is still current to act as PIC under IFR during the grace period but needs to fly the required flight time and approaches before the end of the 12th calendar month.

   d. is restricted to enroute IFR only.

2. Prior to flight under IFR when VOR navigation will be used, the VOR receiver(s) must have been operationally checked, found to be within specifications, and an appropriate record made

   a. by an FAA-approved avionics repair station within the past year.

   b. within the past 10 hours of flight time.

   c. within the past 30 days.

   d. within the past 24 months.

3. To operate in controlled airspace under IFR, an aircraft must have a sensitive-pressure altimeter that has been calibrated by an FAA-approved test station within the past

   a. 12 months. c. 24 months.
   b. 36 months. d. 48 months.

4. According to FAR Part 91, which flight instrument is not required for flight under IFR?

   a. attitude indicator.

   b. turn coordinator.

   c. Vertical speed indicator.

   d. airspeed indicator.

5. A pilot is planning an IFR flight back to Huntsville International Airport (KHSV). The weather is forecast to be 600 BKN, 1 1/2 -RA BR at the time of arrival (+ or - 1 hour). Based on the above, the pilot should determine that

   a. no alternate airport must be filed since the forecast ceiling is well above the DH for the ILS at KHSV.

   b. no alternate airport must be filed because the rule says 600 feet for a precision approach.

   c. an alternate airport must be filed because the forecast visibility is below minimums for the ILS approach.

   d. an alternate airport must be filed because the forecast visibility is less than 3 miles and ceiling is less than 2000 ft.

6. While enroute on an IFR flight in instrument conditions, the pilot notices that one of the Nav/Com receivers has failed. She/he must then

   a. declare an emergency and request vectors to the nearest airport.

   b. descend to visual conditions and land as soon as possible.

   c. notify ATC that this equipment is no longer operational.

   d. continue with the flight as no action is required for a failed receiver if another is available.

7. The difference between MOCA and MEA altitudes as published on a low-altitude enroute chart is

   a. always 1000 feet.

   b. The MEA provides assurance of acceptable navigation signal reception for the full route segment.

   c. a safety factor for altimeter errors.

   d. the minimum separation used by ATC for aircraft along that route.

8. A pilot operating in visual conditions on an IFR flight plan discovers that the VHF communication radio(s) have failed. She/he should then

   a. squawk 7600, remain in visual conditions, land as soon as practical, and notify ATC.

   b. squawk 7500 and continue the flight in accordance with the last clearance received from ATC.

   c. return to the airport of departure.

   d. squawk 7700, proceed to the nearest airport with a published IFR approach, and land.

9. Non-WAAS GPS receivers will provide RAIM messages to alert the pilot that

   a. there are not enough satellites available, or an accuracy degradation has been detected.

   b. the pseudo-range and position information supplied by a satellite are correct.

c. The acronym for Read Airman Information Manual (RAIM) - specific paragraph noted.

d. the mask angle needs to be reinitialized.

10. A pilot receives the following clearance: "Cleared localizer runway 27 approach, circle to land runway 9". At what point may the pilot descend from the published circling MDA?

a. as soon as the pilot breaks out and has runway 27 in sight.

b. at midfield on downwind for runway 9.

c. upon passing the missed approach point.

d. when the runway 9 environment is clearly in sight, the aircraft is in a position to land using normal maneuvers, and a descent at a normal rate can be accomplished and required visibility is met.

11. While conducting an ILS approach at decision height without the runway in sight, a pilot

a. may continue to land.

b. may continue to within 10 feet of the touchdown zone elevation.

c. must immediately execute a missed approach; follow the missed approach procedure, and announce "missed" to ATC.

d. must call the tower and advise of weather conditions.

12. What is the "3000G" indicate on V245 southwest of Bigbee (See L18 excerpt legend)

a. GPS MEA. c. Minimum Crossing Altitude.

b. Ground Clearance. d. Distance to Golf course

13. The words "RADAR REQUIRED" on an instrument approach procedure mean that

a. the aircraft must be equipped with airborne radar to fly this approach.

b. the approach requires operational ATC radar coverage.

c. this is either a PAR or ASR approach.

d. a 4096-code transponder with altitude encoding capability will be required.

14. While planning a trip to Miami, a C-182 pilot receives a weather briefing indicating low ceilings along the entire route of flight. Tops are expected to be 22,000 with possible embedded thunderstorms. Based on this information the pilot

a. continues knowing ATC radar can provide radar vectors through the worst of the weather.

b. determines to monitor HIWAS for convective SIGMET bulletins, which will report the position of all thunderstorms.

c. carefully reconsiders his priorities and options for this trip, knowing ATC radar may not accurately depict the embedded storms.

d. could easily make the trip using an IFR approved handheld GPS with downlink weather.

15. A pilot executes the missed approach at the destination airport due to fog. The pilot must then

a. initiate the missed approach, inform ATC of intentions, i.e., alternate airport, route of flight, another approach, etc.

b. proceed to the alternate airport as previously filed.

c. request special VFR and enter a tight circling approach to landing.

d. hold at the missed approach holding point until advised by ATC of additional procedures to be followed.

16. A pilot flying a C-182 on a straight-in localizer approach to runway 18R at Huntsville (HSV) must execute the missed approach if the runway environment is not in sight at *(see IAP chart at end)*

a. 2:12 minutes past FEKER intersection at 120 knots.

b. 3.9 NM past JASEX intersection.

c. 2:12 minutes past GETEC intersection at 120 knots.

d. 829 feet MSL and 2:56 minutes past GETEC at 90 knots.

17. You are departing a runway that does not have a published obstacle departure procedure (ODP), in low IMC. After your wheels leave the runway surface, what, if anything, should you do before turning on course? (Aim Chapter 5)

a. No published ODP means there are no obstacle issues and you can turn at will.

b. Cross the Departure End of the Runway (DER) at 35 feet AGL or higher, continue climbing runway heading at a minimum gradient of 200 feet per nautical mile to 400 feet above DER.

c. Climb to the circling MDA appropriate for your category of aircraft.

d. Climb to the minimum safe altitude (MSA).

18. You are flying an IAP to a circling approach to landing at 90 knots indicated airspeed. At what point in the approach may you initiate the circle to landing, and when can you descend below MDA?

a. As soon as the runway environment is in sight, and when you can make a normal decent to landing.

b. As soon as you are within 1.3 miles of the runway, and when you are continuously in a position to make a normal decent, using normal maneuvers, to a landing.

c. Only after reaching the MDA, and can land in visual conditions.

d. Only upon reaching the missed approach point, and can land in visual conditions.

19. The airway marking (open-headed arrow) northwest of MASHA intersection on V325 at JUVLO indicates
(see the enroute chart excerpt #1 at the end)

a. the published MEA applies only for southeast bound traffic.

b. a minimum crossing altitude.

c. a DME fix.

d. an MEA, MAA and/or MOCA change point.

20. The symbol northeast of Birmingham's Vulcan VORTAC, on V115, approximately 5 nm northeast of GESTS intersection indicates a *(see the enroute chart excerpt #1 at the end)*

a. minimum crossing altitude.

b. VOR changeover point.

c. VOR airway course change.

d. compulsory reporting point.

21. Regarding obstruction clearance when departing Redstone under IFR,

a. the "T" within the triangle on the approach plate indicates existence of nonstandard takeoff minima and/or Obstacle Departure Procedure.

b. Huntsville ATC will provide obstruction clearance at any altitude.

c. Huntsville ATC expects the instrument pilot to adhere to published takeoff procedures.

d. both a. and c.

22. The number east of Huntsville on the L18 Low Altitude Chart that reads '4_8' is

a. ATC minimum vectoring altitude.

b. the area MOCA.

c. minimum area radio reception altitude.

d. Off route obstruction clearance altitude (OROCA).

23. During an IFR arrival at Redstone Army Airfield a pilot receives the following clearance: "Cleared RNAV 17 approach, circle to land runway 35". The pilot fixes his position passing over NICGI intersection then, upon breaking out of the clouds, he should (*see IAP chart at the end)*

    a. circle to enter right downwind for runway 35, maintain 1280 feet MSL until in a position to land.

    b. circle to enter left downwind for runway 35, maintain 1280 feet MSL until in a position to land.

    c. circle to enter left downwind for runway 35, maintain 855 feet MSL until in a position to land.

    d. circle to enter right downwind for runway 35, maintain 855 feet MSL until in a position to land.

    (NOTE: For purposes of this test only, ignore NOTAMs concerning IFR operations at KHUA.)

24. You are flying a GPS approach, and at 2300 MSL and one mile before reaching the FAF (or FAWP), the GPS receiver gives a "RAIM/Loss of Integrity" warning. You decide to abort the procedure and execute a missed approach. The missed approach procedure calls for a straight-ahead climb to 2000 then a climbing right turn to 4000 intercepting a course to a holding waypoint. What do you do?

    a. Start a climb straight ahead to 4000 immediately and hold at the MAP.

    b. Fly straight ahead to MAP, do not descend, join missed approach procedure and contact ATC.

    c. Start a climbing right hand turn immediately.

    d. Climb straight ahead, start a right hand turn on reaching 4000.

25. The intersection marking at CRAND east of Chattanooga's Choo Choo (GQO) VOR on V54 indicates a *(See Low Altitude Enroute Chart Excerpt #2 at end)*

    a. compulsory reporting point.

    b. VOR changeover point.

    c. minimum reception altitude.

    d. minimum crossing altitude.

26. When either R-2104A or R-2104C is active, Huntsville Approach will not clear you for a published instrument approach into KHUA under IFR, without prior coordination with and permission from Redstone Tower. If R-2104A only is active, and you arrive in daytime under marginal VFR conditions, with Redstone Tower open, what are your options to get into Redstone?

    a. Fly an approach into KHSV and land or if conditions allow fly VFR to Redstone.

    b. Request a visual or contact approach to KHUA.

    c. There is no way.

    d. Declare an emergency and request a PAR/GCA approach into KHUA.

27. An instrument approach procedure having LPV or LNAV/VNAV minima requires what kind of equipment to use those minima?

    a. a Phase II ILS receiver

    b. a WAAS-certified GPS receiver

    c. a TSO C129a-certified GPS receiver

    d. Transponder Landing System (TLS) airborne component

28. An RNAV STAR procedure is identified on the chart as an RNAV 1 procedure. Under what conditions can you fly that procedure?

    a. Your aircraft must be equipped with GLS (GNSS Landing System)

    b. Your aircraft must be equipped with an IFR-Certified WAAS or non-WAAS GPS installation.

    c. Your aircraft must be equipped with a certified Radar NAV (RNAV) receiver Type 1, and the procedure can be flown only at small airports having Simplified Terminal Approach Radar (STAR)

    d. The pilot must have an RNAV endorsement.

29. If during a circling maneuver, visual reference to the runway is lost, what should the pilot do?

    a. Continue downwind and climb to a safe altitude.

    b. Fly the approach to the opposite runway backwards until above MDA.

    c. Establish yourself on the published missed approach course by initiating a climbing turn towards the landing runway.

    d. Circle back to the missed approach point and hold at MDA, make a new plan, inform ATC.

30. Forecast conditions at your destination require you to file an alternate airport. Your preferred alternate has only a VOR/DME approach. Your airplane is not equipped with DME. Can you

file that airport as the alternate if (1) your airplane is equipped with a non-WAAS IFR GPS, and (2) your airplane is equipped with a WAAS-certified IFR GPS?

a. No, No.b. No, Yes. c. Yes, No. d. Yes, Yes.

31.

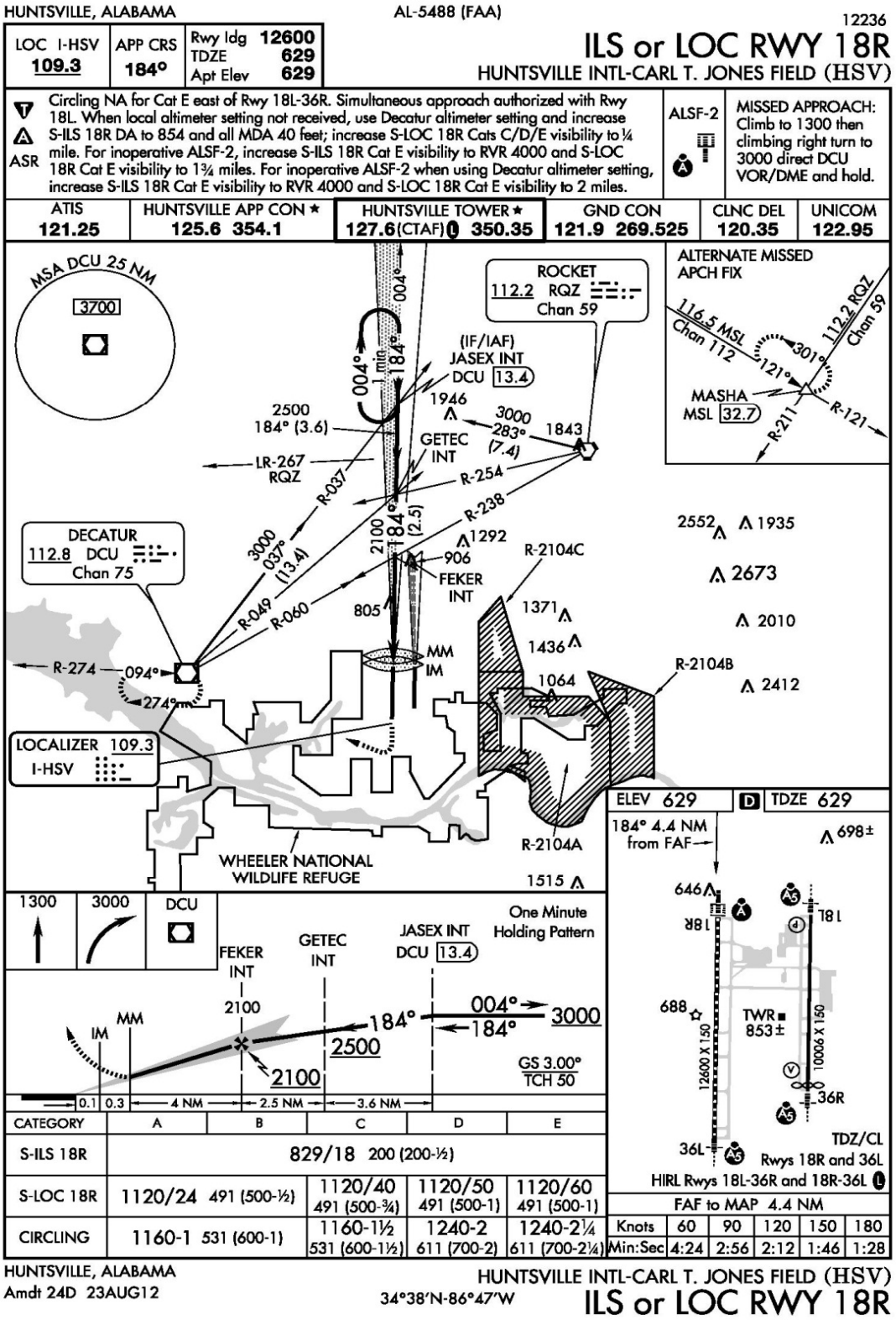

You are on the ILS approach to RWY 18L at KHSV. Upon reaching DA, you have the required flight visibility and the localizer and glideslope needles are centered. You look down and can see and identify the approach lights, but you cannot yet see the runway or any other lights or markings associated with it. Can you descend below the DA down to 100 ft HAT based on seeing only the approach lights? *(See IAP chart and approach lighting chart at end)*

a. Yes b. No

32. You are filing for an alternate airport because your destination airport does not meet the minimum weather requirements ('123' rule). You plan to use an RNAV GPS approach at your destination. If you must use your alternate, can you use an RNAV GPS approach?

a. Yes if the alternate airport meets alternate minimum requirements.

b. No. Once you've attempted a GPS approach you must select an approach that does not rely on GPS.

c. Yes, but only if your GPS is a WAAS unit certificated under TSO-C-145/C-146.

d. No but you can substitute your GPS for any DME or VOR requirements of the approach.

33. You have selected an RNAV approach on your GPS WAAS receiver at an airport that offers an LPV approach. After the FAWP you get a VERTICAL OFF flag on the receiver. According to AIM Chapter 1, what are your options?

a. You must abandon the approach and fly to the MAWP before continuing the missed approach procedure.

b. You may elect to continue the approach but only to LNAV minimums.

c. The GPS WAAS receiver will continue to give reliable guidance to complete the LPV.

d. The WAAS GPS will automatically "fail down" and give you the next most accurate approach.

HUNTSVILLE, ALABAMA
AL-5488 (FAA)
12236
ILS or LOC RWY 18R
HUNTSVILLE INTL-CARL T. JONES FIELD (HSV)
LOC I-HSV 109.3
APP CRS 184°
Rwy ldg 12600
TDZE 629
Apt Elev 629
Circling NA for Cat E east of Rwy 18L-36R. Simultaneous approach authorized with Rwy 18L. When local altimeter setting not received, use Decatur altimeter setting and increase S-ILS 18R DA to 854 and all MDA 40 feet; increase S-LOC 18R Cats C/D/E visibility to ¼ mile. For inoperative ALSF-2, increase S-ILS 18R Cat E visibility to RVR 4000 and S-LOC 18R Cat E visibility to 1¾ miles. For inoperative ALSF-2 when using Decatur altimeter setting, increase S-ILS 18R Cat E visibility to RVR 4000 and S-LOC 18R Cat E visibility to 2 miles.
ASR
ALSF-2
MISSED APPROACH: Climb to 1300 then climbing right turn to 3000 direct DCU VOR/DME and hold.
ATIS 121.25
HUNTSVILLE APP CON ★ 125.6 354.1
HUNTSVILLE TOWER ★ 127.6 (CTAF) 350.35
GND CON 121.9 269.525
CLNC DEL 120.35
UNICOM 122.95
MSA DCU 25 NM
3700
ROCKET 112.2 RQZ Chan 59
(IF/IAF) JASEX INT DCU 13.4
004°
184°
1 min
2500 184° (3.6)
1946
3000 283° (7.4)
1843
GETEC INT
LR-267 RQZ
R-037
R-254
R-238
2100 184° (2.5)
1292
906
FEKER INT
3000 037° (13.4)
R-049
R-060
805
MM
IM
DECATUR 112.8 DCU Chan 75
R-274
094°
274°
LOCALIZER 109.3 I-HSV
WHEELER NATIONAL WILDLIFE REFUGE
R-2104C
1371
1436
1064
R-2104B
R-2104A
1515
2552
1935
2673
2010
2412
ALTERNATE MISSED APCH FIX
116.5 MSL Chan 112
112.2 RQZ Chan 59
301°
121°
MASHA MSL 32.7
R-211
R-121
SE-4, 20 SEP 2012 to 18 OCT 2012
1300
3000
DCU
One Minute Holding Pattern
FEKER INT
GETEC INT
JASEX INT DCU 13.4
2100
MM
IM
184°
004°
184°
3000
2500
2100
GS 3.00°
TCH 50
0.1
0.3
4 NM
2.5 NM
3.6 NM
ELEV 629
TDZE 629
184° 4.4 NM from FAF
698±
646
18R
18L
688
TWR 853±
12600 X 150
10006 X 150
36R
36L
TDZ/CL
Rwys 18R and 36L
HIRL Rwys 18L-36R and 18R-36L
FAF to MAP 4.4 NM
Knots 60 90 120 150 180
Min:Sec 4:24 2:56 2:12 1:46 1:28
CATEGORY A B C D E
S-ILS 18R 829/18 200 (200-½)
S-LOC 18R 1120/24 491 (500-½) 1120/40 491 (500-¾) 1120/50 491 (500-1) 1120/60 491 (500-1)
CIRCLING 1160-1 531 (600-1) 1160-1½ 531 (600-1½) 1240-2 611 (700-2) 1240-2¼ 611 (700-2¼)

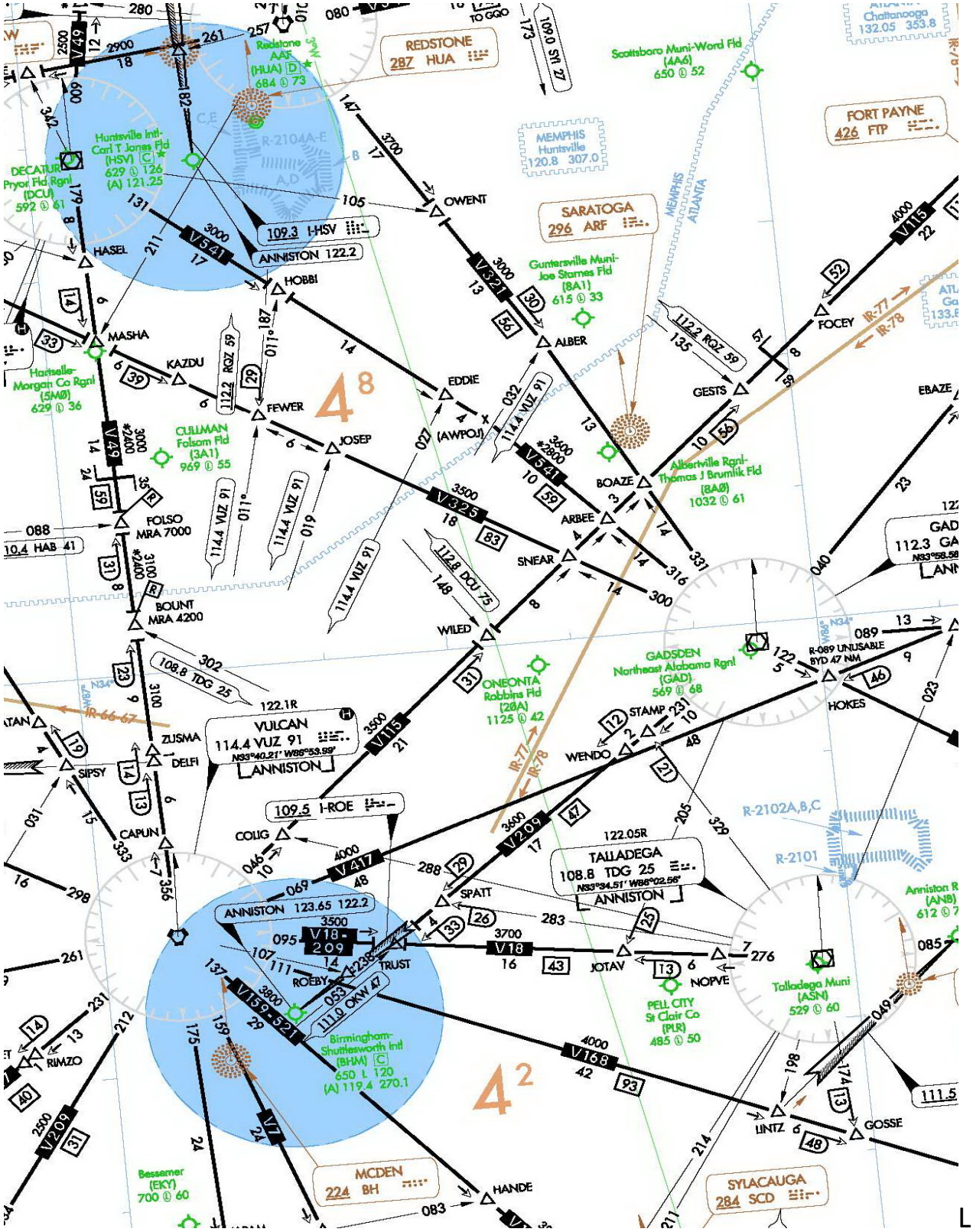

HUNTSVILLE, ALABAMA
Amdt 24D 23AUG12
34°38′N-86°47′W
HUNTSVILLE INTL-CARL T. JONES FIELD (HSV)
ILS or LOC RWY 18R

ow-Altitude Enroute Chart Excerpt #1

REDSTONE ARSENAL, ALABAMA

RNAV (GPS) RWY 17

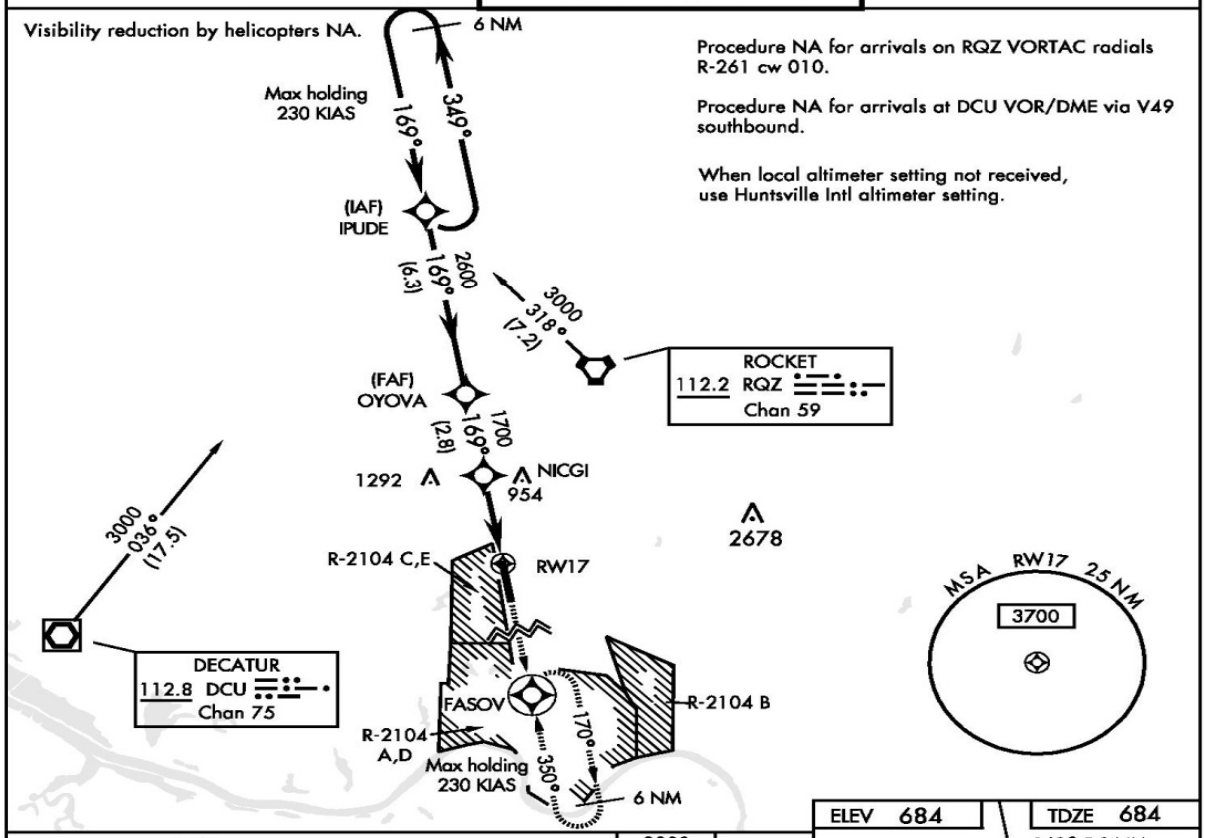

AL-703 [USA] REDSTONE AAF (KHUA)

APCH CRS	Rwy ldg	7297
169°	TDZE	684
	Arpt Elev	684

* When ALS inop, increase CAT CDE vis ¼ mile.
NA ** Circling not authorized E of Rwy 17-35.

SALS A2

MISSED APPROACH: Climb to 3000 direct FASOV and hold.

HUNTSVILLE APP CON
E 125.6 354.1 W 118.05 239.0

REDSTONE TOWER ★
126.95 (CTAF) 290.275

PAR

Visibility reduction by helicopters NA.

Procedure NA for arrivals on RQZ VORTAC radials R-261 cw 010.

Procedure NA for arrivals at DCU VOR/DME via V49 southbound.

When local altimeter setting not received, use Huntsville Intl altimeter setting.

SE-4, 23 AUG 2012 to 20 SEP 2012

SE-4, 23 AUG 2012 to 20 SEP 2012

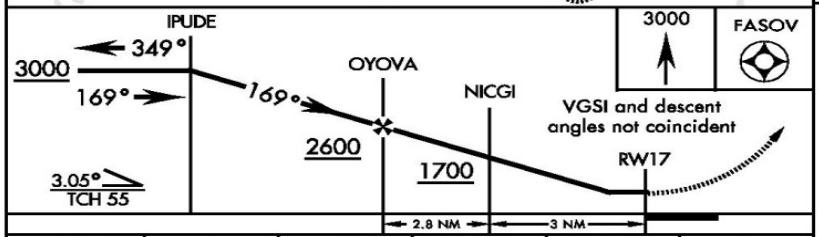

ELEV 684 TDZE 684

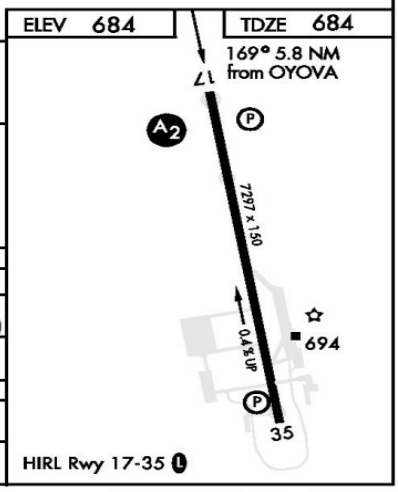

CATEGORY	A	B	C	D	E
LNAV MDA*	1280-1	596 (600-1)	1280-1¼ 596 (600-1¼)	1280-1½ 596 (600-1½)	1280-1¾ 596 (600-1¾)
CIRCLING **	1280-1	596 (600-1)	1280-1½ 596 (600-1½)	1280-2 596 (600-2)	1600-3 916 (1000-3)
HUNTSVILLE INTL ALTIMETER SETTING MINIMA					
LNAV MDA*	1300-1	616 (700-1)	1300-1½ 616 (700-1½)	1300-1¾ 616 (700-1¾)	1300-2 616 (700-2)
CIRCLING **	1300-1	616 (700-1)	1300-1¾ 616 (700-1¾)	1300-2 616 (700-2)	1620-3 936 (1000-3)

HIRL Rwy 17-35

REDSTONE ARSENAL, ALABAMA 34° 41'N-86° 41'W REDSTONE AAF (KHUA)

Orig B 11349

RNAV (GPS) RWY 17

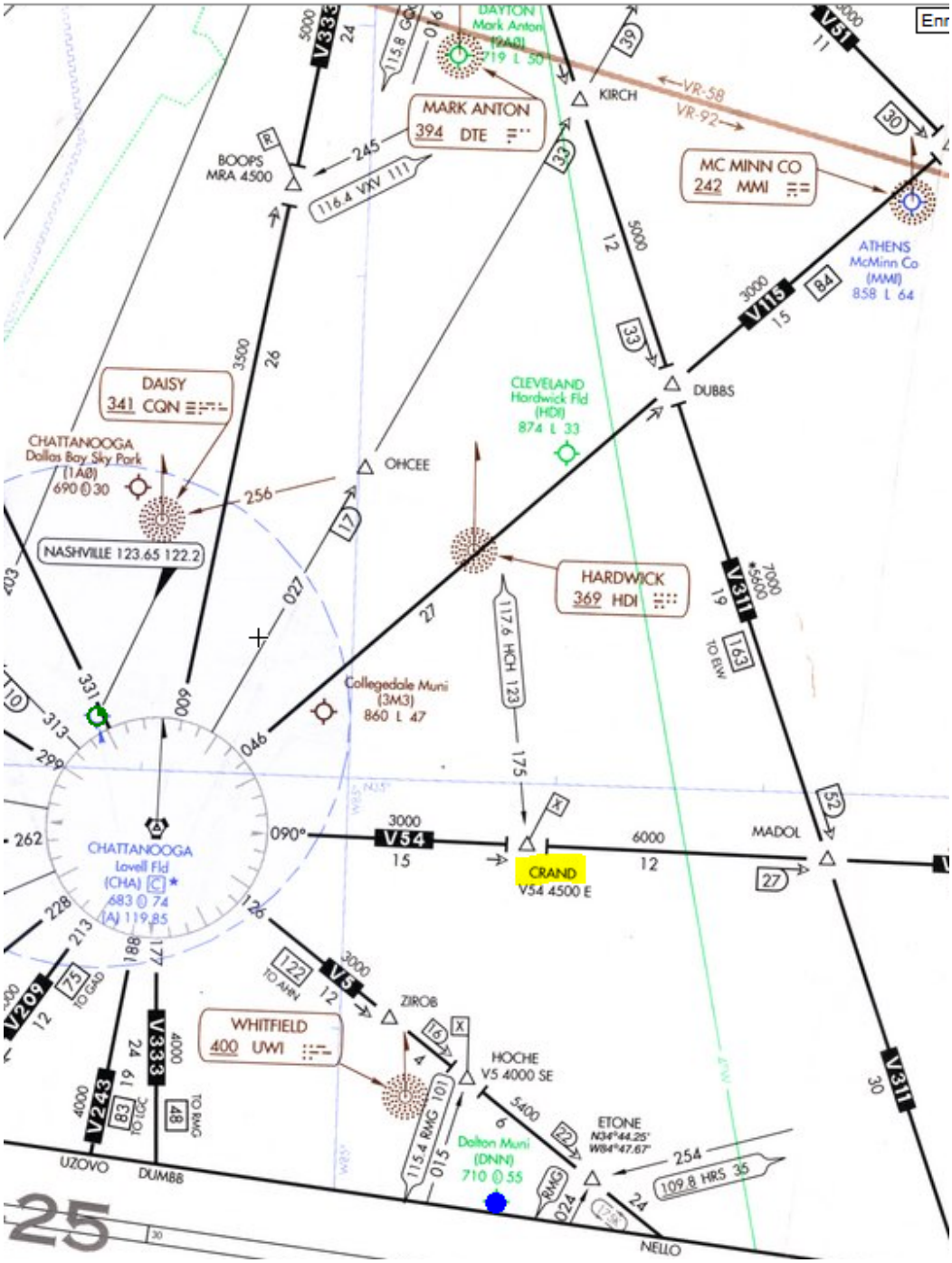

IFR LOW ALTITUDE ENROUTE CHART EXCERPT #2

04330

LEGEND

INSTRUMENT APPROACH PROCEDURES (CHARTS)

APPROACH LIGHTING SYSTEM - UNITED STATES

Approach lighting and visual glide slope systems are indicated on the airport sketch by an identifier, e.g., A2, V, etc.

A dot " • " portrayed with approach lighting letter identifier indicates sequenced flashing lights (F) installed with the approach lighting system e.g., A1. Negative symbology, e.g., A1, V indicates Pilot Controlled Lighting (PCL).

RUNWAY TOUCHDOWN ZONE AND CENTERLINE LIGHTING SYSTEMS

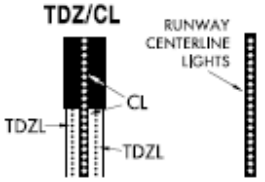

TDZ/CL

AVAILABILITY of TDZ/CL will be shown by NOTE in SKETCH e.g. "TDZ/CL Rwy 15"

APPROACH LIGHTING SYSTEM

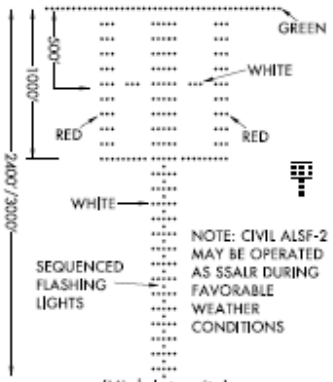

A

ALSF-2

(High Intensity)
LENGTH 2400/3000 FEET

APPROACH LIGHTING SYSTEM

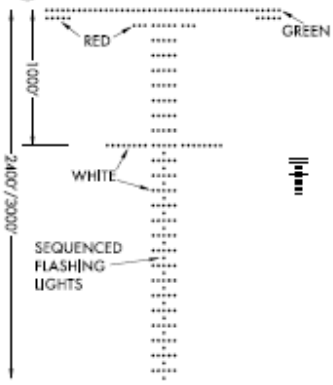

A1

ALSF-1

(High Intensity)
LENGTH 2400/3000 FEET

SHORT APPROACH LIGHTING SYSTEM

A2

SALS/SALSF

(High Intensity)

SAME AS INNER 1500' OF ALSF-1

SIMPLIFIED SHORT APPROACH LIGHTING SYSTEM

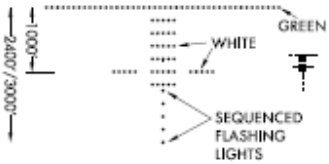

with Runway Alignment Indicator Lights

A3

SSALR

(High Intensity)
LENGTH 2400/3000 FEET

MEDIUM INTENSITY (**MALS** and **MALSF**) OR SIMPLIFIED SHORT (**SSALS** and **SSALF**) APPROACH LIGHTING SYSTEMS

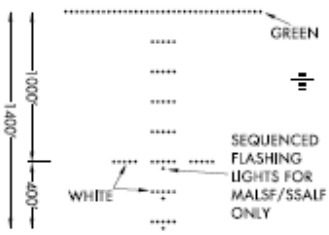

A4

LENGTH 1400 FEET

MEDIUM INTENSITY APPROACH LIGHTING SYSTEM

with Runway Alignment Indicator Lights

A5

MALSR

SAME LIGHT CONFIGURATION AS SSALR.

OMNIDIRECTIONAL APPROACH LIGHTING SYSTEM

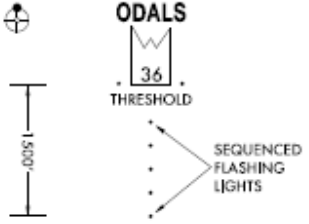

ODALS

LENGTH 1500 FEET

VISUAL APPROACH SLOPE INDICATOR

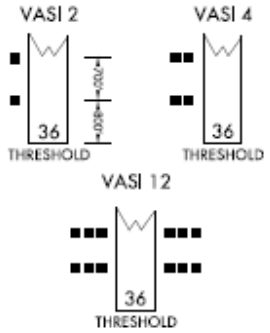

V

VASI

VISUAL APPROACH SLOPE INDICATOR WITH STANDARD THRESHOLD CLEARANCE PROVIDED.

ALL LIGHTS WHITE — TOO HIGH

FAR LIGHTS RED, NEAR LIGHTS WHITE — ON GLIDE SLOPE

ALL LIGHTS RED — TOO LOW

VISUAL APPROACH SLOPE INDICATOR

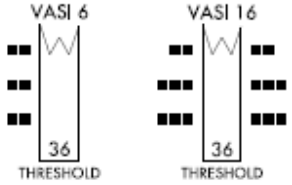

V3

VASI

VISUAL APPROACH SLOPE INDICATOR WITH A THRESHOLD CROSSING HEIGHT TO ACCOMODATE LONG BODIED OR JUMBO AIRCRAFT.

HUNTSVILLE, ALABAMA — AL-5488 (FAA) — 12068

LOC I-TVN	APP CRS	Rwy ldg	10006
111.9	182°	TDZE	609
		Apt Elev	629

ILS or LOC RWY 18L

HUNTSVILLE INTL-CARL T. JONES FIELD (HSV)

When local altimeter setting not received, use Decatur altimeter setting and increase DA 834 and all MDA 40 feet, increase FEKSO fix minimums S-LOC 18L Cat C visibility to RVR 4000, and Cat E visibility to RVR 5000. For inoperative MALSR increase S-ILS 18L Cat E visibility to RVR 4000 and S-LOC 18L Cat E visibility to 2; FEKSO fix minimums increase S-LOC 18L Cat E visibility to RVR 6000. For inoperative MALSR when using Decatur altimeter setting, increase S-ILS 18L Cat E visibility to RVR 4000, S-LOC 18L Cat E visibility to 2; FEKSO fix minimums increase S-LOC 18L Cat E visibility to 1½. Circling NA for Cat E east of Rwy 18L-36R.
** RVR 1800 authorized with the use of FD or AP or HUD to DA. Simultaneous approach authorized with ILS or LOC Rwy 18R, ILS Rwy 18R (Cat II).

ASR

MALSR

MISSED APPROACH: Climb to 3000 via heading 182° and DCU VOR/DME R-131 to HOBBI INT/DCU 16.9 DME and hold.

ATIS	HUNTSVILLE APP CON ★	HUNTSVILLE TOWER ★	GND CON	CLNC DEL	UNICOM
121.25	125.6 354.1	127.6 (CTAF) 350.35	121.9 269.525	120.35	122.95

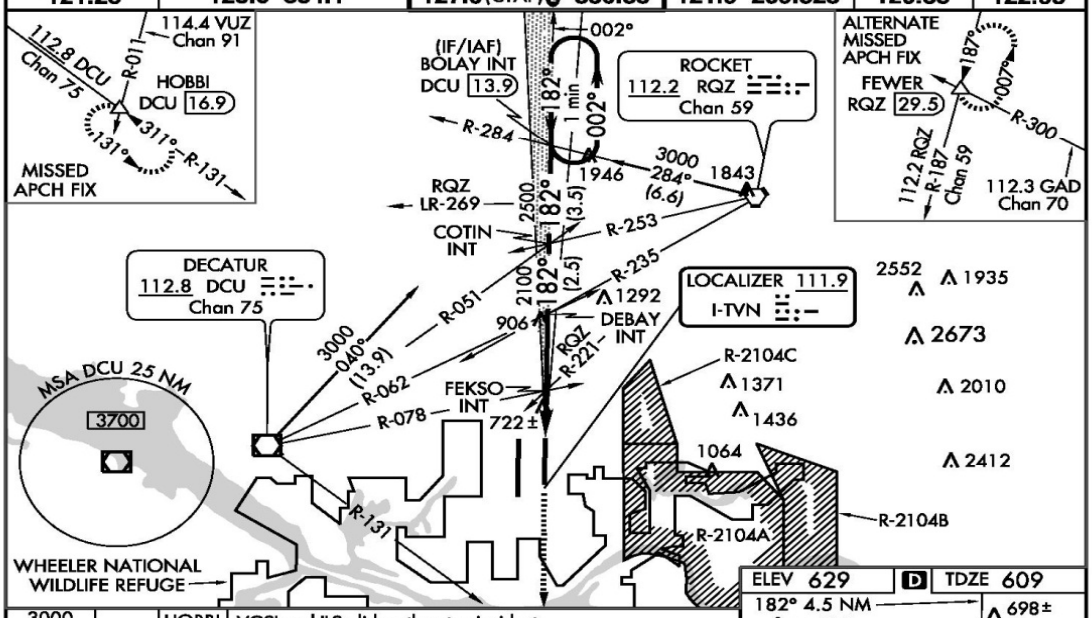

SE-4, 20 SEP 2012 to 18 OCT 2012

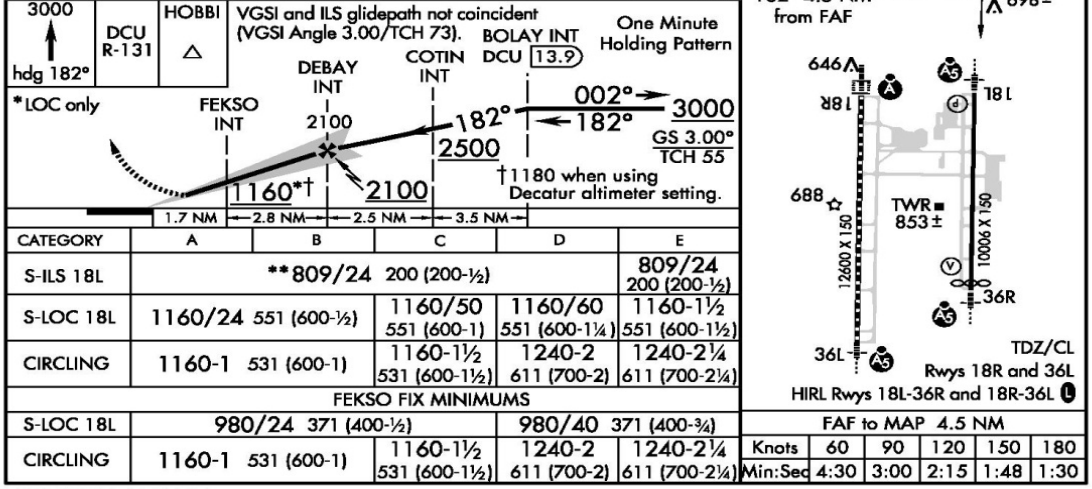

CATEGORY	A	B	C	D	E
S-ILS 18L	**809/24 200 (200-½)				809/24 200 (200-½)
S-LOC 18L	1160/24 551 (600-½)		1160/50 551 (600-1)	1160/60 551 (600-1¼)	1160-1½ 551 (600-1½)
CIRCLING	1160-1 531 (600-1)		1160-1½ 531 (600-1½)	1240-2 611 (700-2)	1240-2¼ 611 (700-2¼)
FEKSO FIX MINIMUMS					
S-LOC 18L	980/24 371 (400-½)			980/40 371 (400-¾)	
CIRCLING	1160-1 531 (600-1)		1160-1½ 531 (600-1½)	1240-2 611 (700-2)	1240-2¼ 611 (700-2¼)

FAF to MAP 4.5 NM

Knots	60	90	120	150	180
Min:Sec	4:30	3:00	2:15	1:48	1:30

HUNTSVILLE, ALABAMA
Amdt 4B 08MAR12

34°38′N-86°47′W

HUNTSVILLE INTL-CARL T. JONES FIELD (HSV)
ILS or LOC RWY 18L

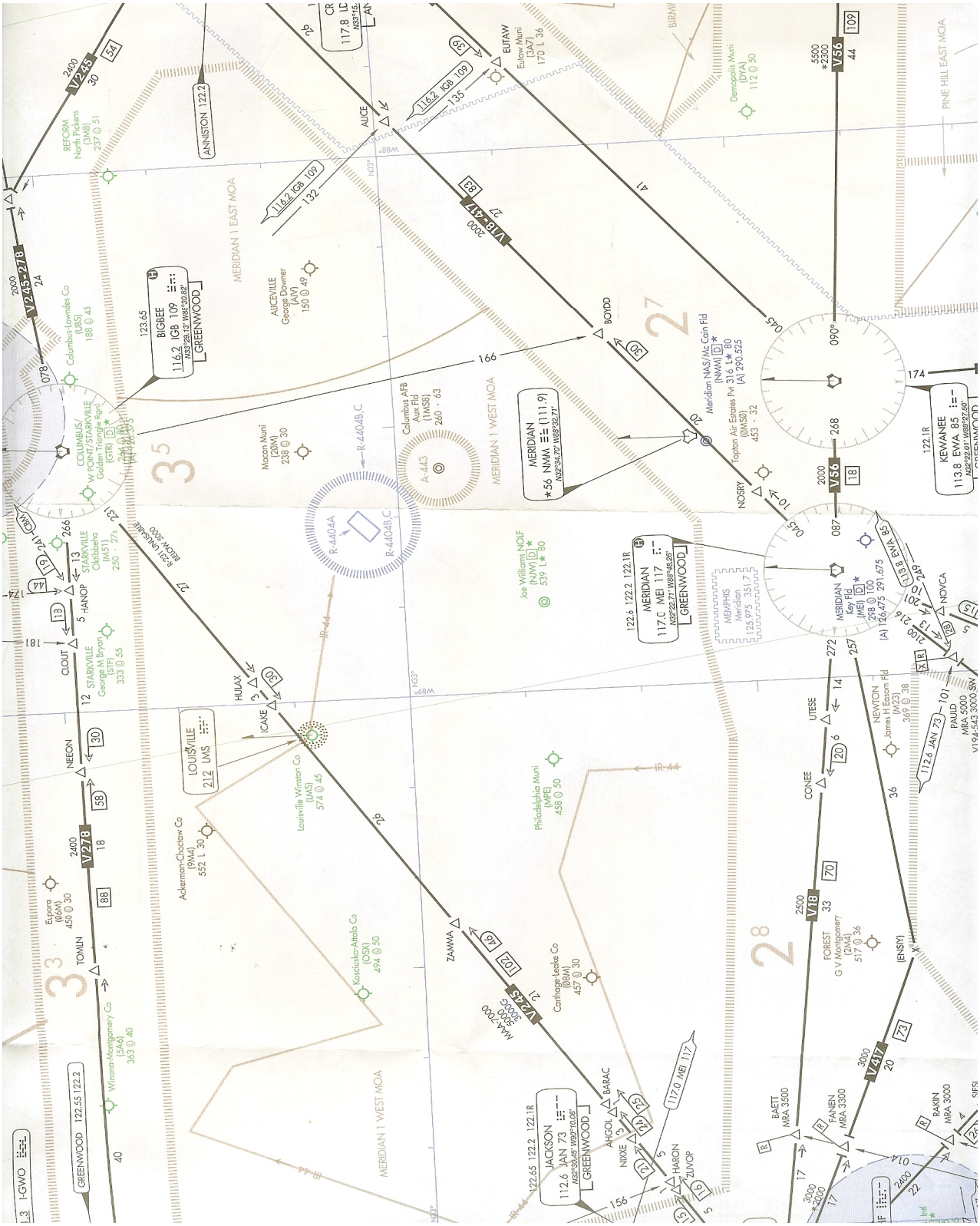

L-18 Chart IFR LOW ALTITUDE ENROUTE CHART EXCERPT #3

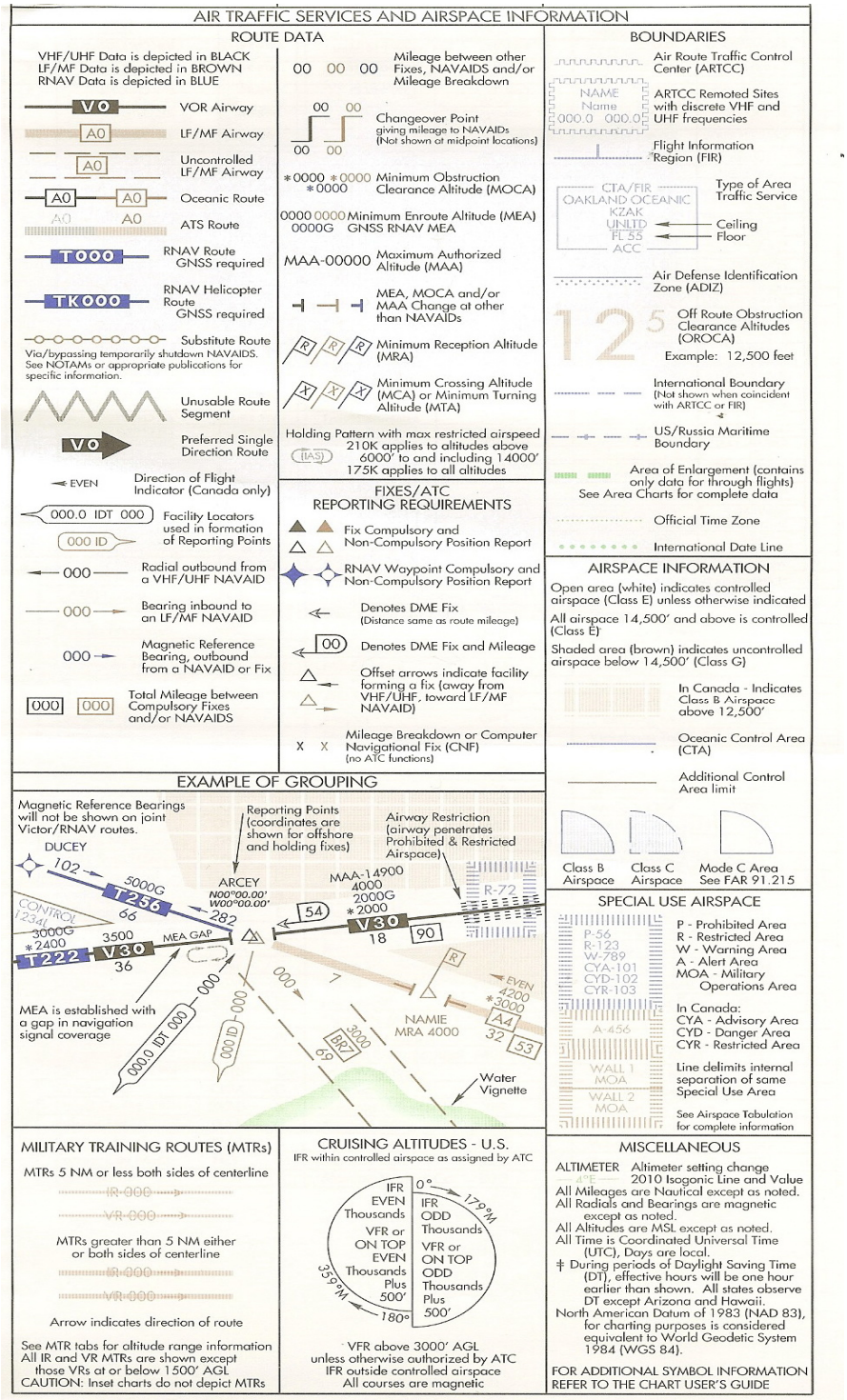
AIR TRAFFIC SERVICES AND AIRSPACE INFORMATION
ROUTE DATA
VHF/UHF Data is depicted in BLACK
LF/MF Data is depicted in BROWN
RNAV Data is depicted in BLUE
VOR Airway
LF/MF Airway
Uncontrolled LF/MF Airway
Oceanic Route
ATS Route
RNAV Route GNSS required
RNAV Helicopter Route GNSS required
Substitute Route
Via/bypassing temporarily shutdown NAVAIDS. See NOTAMs or appropriate publications for specific information.
Unusable Route Segment
Preferred Single Direction Route
Direction of Flight Indicator (Canada only)
Facility Locators used in formation of Reporting Points
Radial outbound from a VHF/UHF NAVAID
Bearing inbound to an LF/MF NAVAID
Magnetic Reference Bearing, outbound from a NAVAID or Fix
Total Mileage between Compulsory Fixes and/or NAVAIDS
Mileage between other Fixes, NAVAIDS and/or Mileage Breakdown
Changeover Point giving mileage to NAVAIDs (Not shown at midpoint locations)
Minimum Obstruction Clearance Altitude (MOCA)
Minimum Enroute Altitude (MEA)
GNSS RNAV MEA
Maximum Authorized Altitude (MAA)
MEA, MOCA and/or MAA Change at other than NAVAIDs
Minimum Reception Altitude (MRA)
Minimum Crossing Altitude (MCA) or Minimum Turning Altitude (MTA)
Holding Pattern with max restricted airspeed 210K applies to altitudes above 6000' to and including 14000' 175K applies to all altitudes
FIXES/ATC REPORTING REQUIREMENTS
Fix Compulsory and Non-Compulsory Position Report
RNAV Waypoint Compulsory and Non-Compulsory Position Report
Denotes DME Fix (Distance same as route mileage)
Denotes DME Fix and Mileage
Offset arrows indicate facility forming a fix (away from VHF/UHF, toward LF/MF NAVAID)
Mileage Breakdown or Computer Navigational Fix (CNF) (no ATC functions)
BOUNDARIES
Air Route Traffic Control Center (ARTCC)
ARTCC Remoted Sites with discrete VHF and UHF frequencies
Flight Information Region (FIR)
Type of Area Traffic Service
Ceiling
Floor
Air Defense Identification Zone (ADIZ)
Off Route Obstruction Clearance Altitudes (OROCA)
Example: 12,500 feet
International Boundary (Not shown when coincident with ARTCC or FIR)
US/Russia Maritime Boundary
Area of Enlargement (contains only data for through flights) See Area Charts for complete data
Official Time Zone
International Date Line
AIRSPACE INFORMATION
Open area (white) indicates controlled airspace (Class E) unless otherwise indicated
All airspace 14,500' and above is controlled (Class E)
Shaded area (brown) indicates uncontrolled airspace below 14,500' (Class G)
In Canada - Indicates Class B Airspace above 12,500'
Oceanic Control Area (CTA)
Additional Control Area limit
Class B Airspace
Class C Airspace
Mode C Area See FAR 91.215
EXAMPLE OF GROUPING
Magnetic Reference Bearings will not be shown on joint Victor/RNAV routes.
Reporting Points (coordinates are shown for offshore and holding fixes)
Airway Restriction (airway penetrates Prohibited & Restricted Airspace)
DUCEY
ARCEY
MAA-14900
R-72
MEA GAP
MEA is established with a gap in navigation signal coverage
NAMIE
MRA 4000
Water Vignette
SPECIAL USE AIRSPACE
P - Prohibited Area
R - Restricted Area
W - Warning Area
A - Alert Area
MOA - Military Operations Area
In Canada:
CYA - Advisory Area
CYD - Danger Area
CYR - Restricted Area
Line delimits internal separation of same Special Use Area
See Airspace Tabulation for complete information
MILITARY TRAINING ROUTES (MTRs)
MTRs 5 NM or less both sides of centerline
MTRs greater than 5 NM either or both sides of centerline
Arrow indicates direction of route
See MTR tabs for altitude range information
All IR and VR MTRs are shown except those VRs at or below 1500' AGL
CAUTION: Inset charts do not depict MTRs
CRUISING ALTITUDES - U.S.
IFR within controlled airspace as assigned by ATC
IFR EVEN Thousands
VFR or ON TOP EVEN Thousands Plus 500'
IFR ODD Thousands
VFR or ON TOP ODD Thousands Plus 500'
VFR above 3000' AGL unless otherwise authorized by ATC
IFR outside controlled airspace
All courses are magnetic
MISCELLANEOUS
ALTIMETER Altimeter setting change
2010 Isogonic Line and Value
All Mileages are Nautical except as noted.
All Radials and Bearings are magnetic except as noted.
All Altitudes are MSL except as noted.
All Time is Coordinated Universal Time (UTC), Days are local.
‡ During periods of Daylight Saving Time (DT), effective hours will be one hour earlier than shown. All states observe DT except Arizona and Hawaii.
North American Datum of 1983 (NAD 83), for charting purposes is considered equivalent to World Geodetic System 1984 (WGS 84).
FOR ADDITIONAL SYMBOL INFORMATION REFER TO THE CHART USER'S GUIDE

L18 Legend